1 speel met 6 ballen.

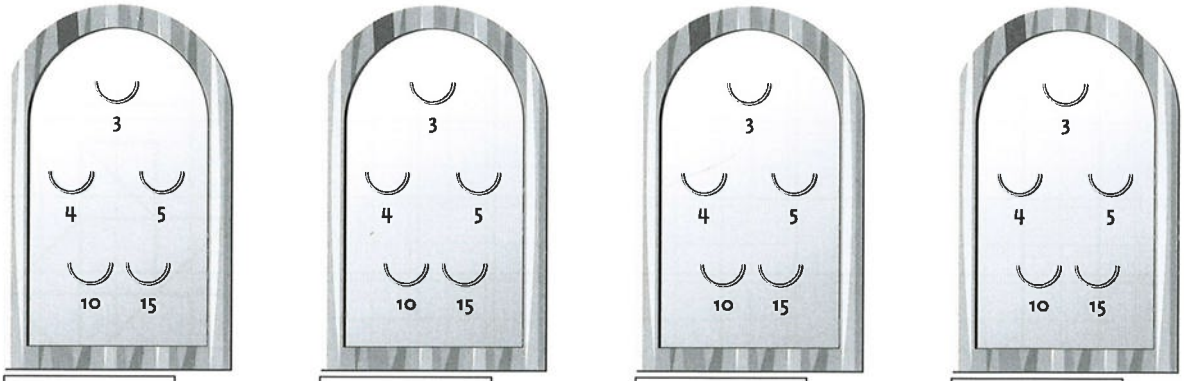

teken ze.

jet	pim	jip	lot
30 punten	27 punten	50 punten	60 punten

2 hoe lang is de hele weg?

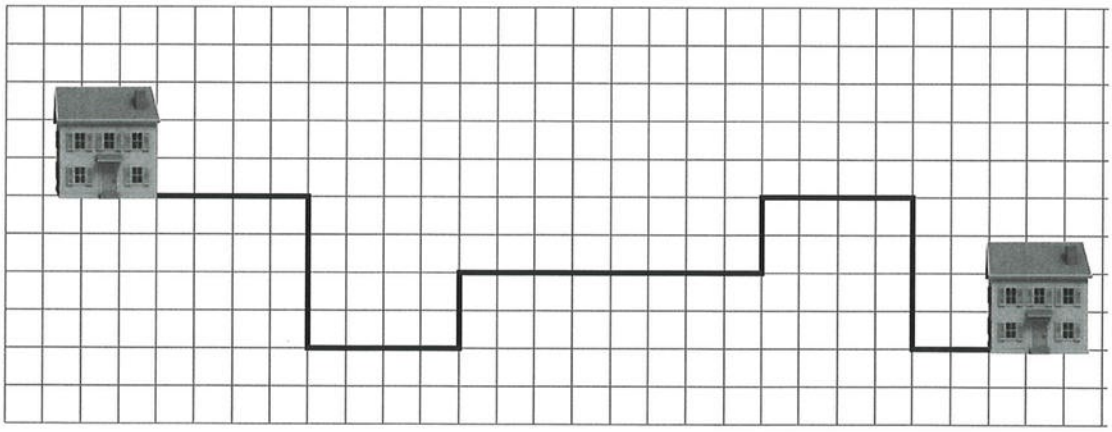

tip!

1 km _____

3 teken de pijlen.

samen 20

4 → 1 → 5 ↓

7 8 10

samen 29

4 1 5

7 8 10

samen 35

4 1 5

7 8 10

samen 25

6 3 5

9 10 6

samen 20

6 3 5

9 10 6

samen 39

6 3 5

9 10 6

4

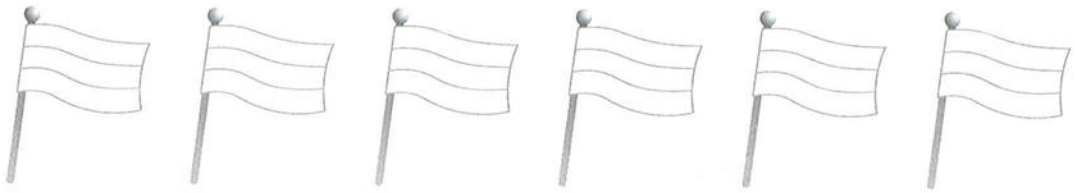

kleur elke vlag anders.
gebruik 3 kleuren.

5 **wat is meer?**
kleur dat vak rood.

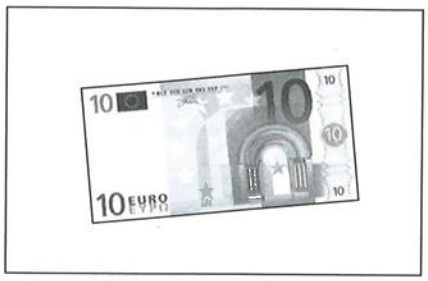

of

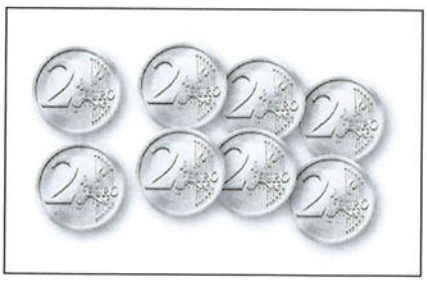

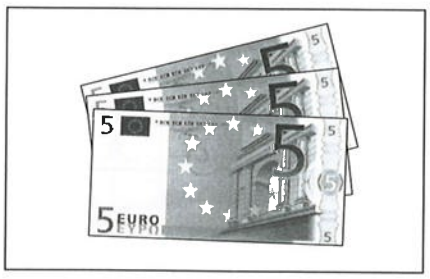

of

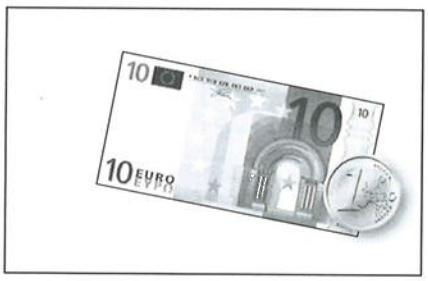

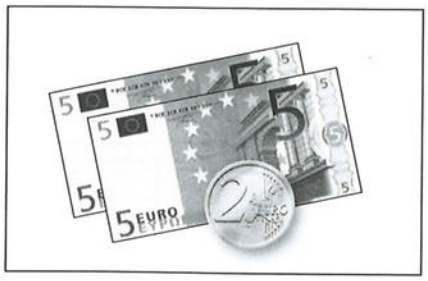

of

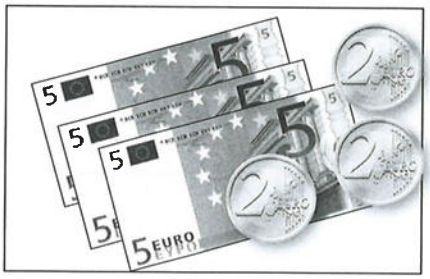

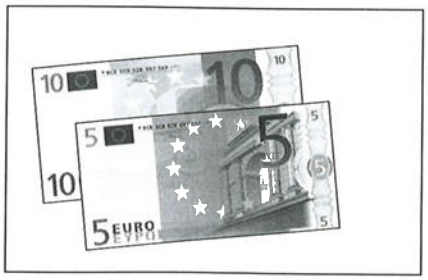

of

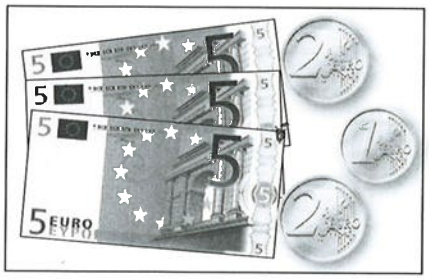

6 spiegel en kleur.

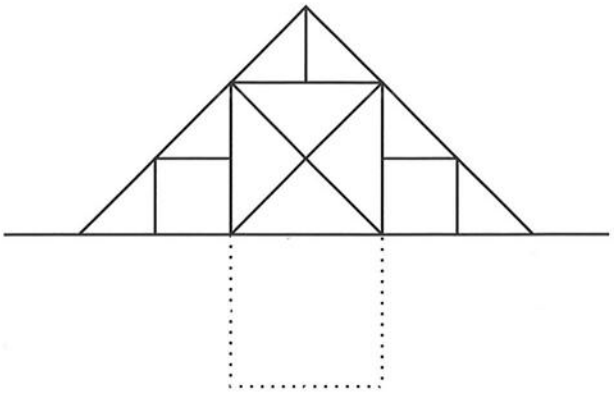

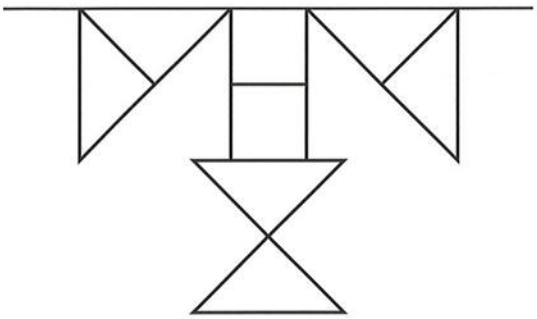

7 vul in.

steeds 15.

→ 15

↓ 15

4	6	5
6	5	4
5	4	6

→ 15

↓ 15

3		5
	5	
5		7

→ 15

↓ 15

	8	
2		8
	2	

8 welke getallen in de hokjes?

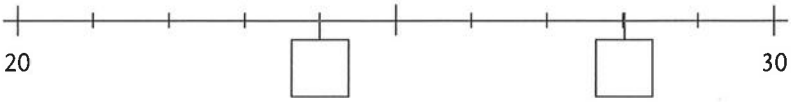

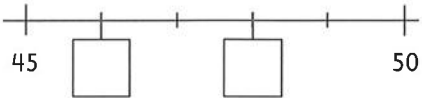

tip!

9 snabbelen.

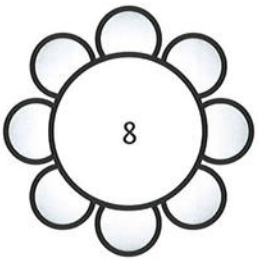

1	8	3	4

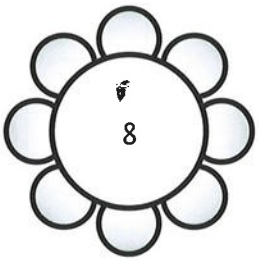

2	6	7	9

tip!

10 vouwen.

roos vouwt een blaadje 2 keer dubbel.

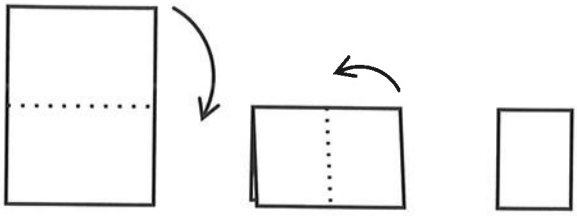

daarna knipt ze er stukjes uit.

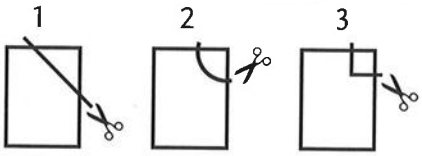

ze vouwt de blaadjes weer open.
hoe zien ze er nu uit?
teken.

1

2

3

11 in welke bakken zit evenveel?

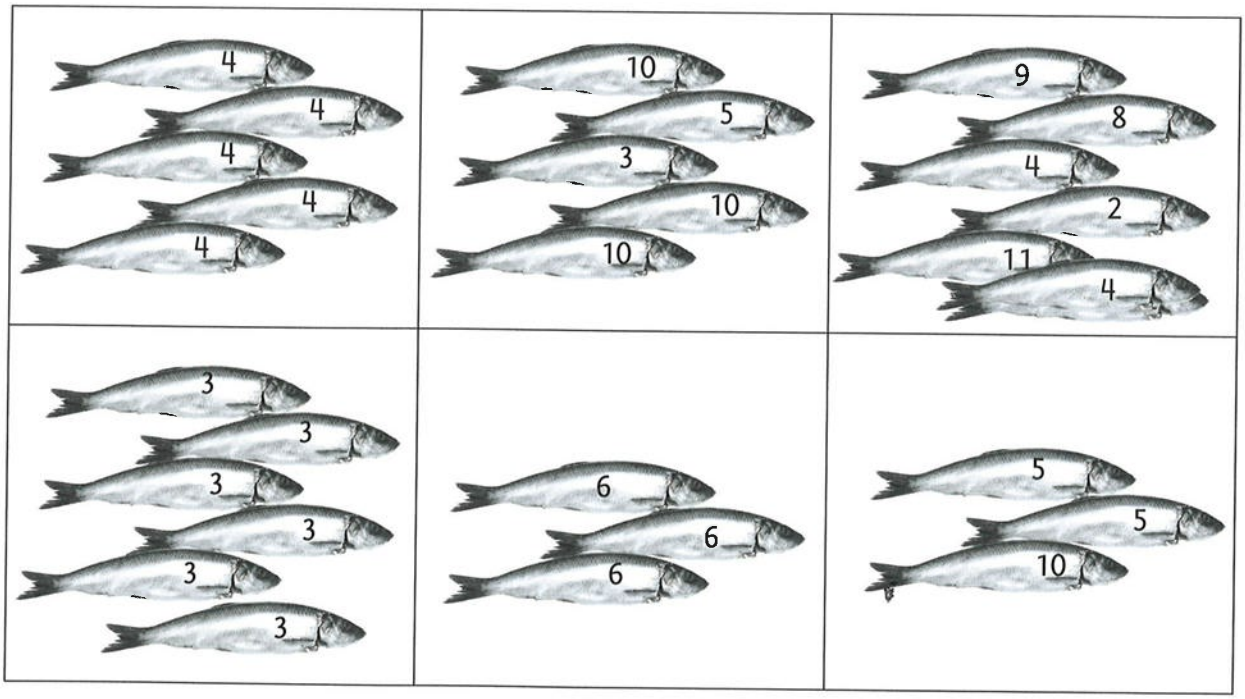

kleur in dezelfde kleur.

12 kleur in.

4 kleuren: blauw, geel, rood en groen.
elke rij, elke kolom en de 2 diagonalen (schuin) moeten verschillende kleuren hebben.
dus bijvoorbeeld: blauw – geel – rood – groen.
en niet: blauw – blauw – rood – groen.

13 rij van fibonacci.

kijk goed en vul in.

1	2	3	5	8				

nu nog een keer.

3	4	7					

maak er nu zelf één:

14 hoe lang is de hele weg?

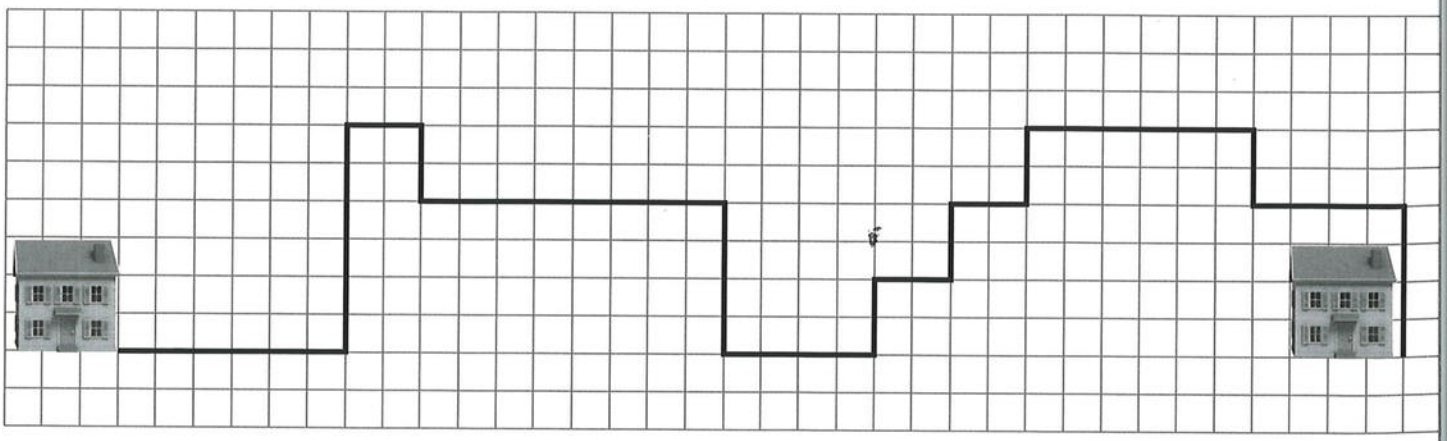

1 km _____

15 hoeveel heb je over?

je hebt:	je koopt:	je hebt over:
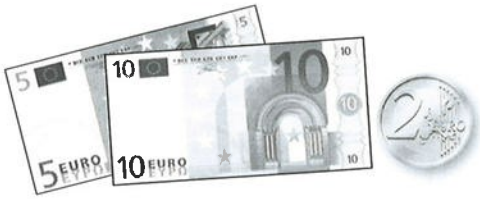	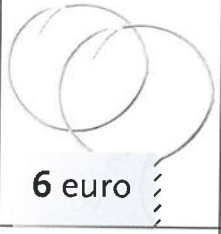 6 euro	_____
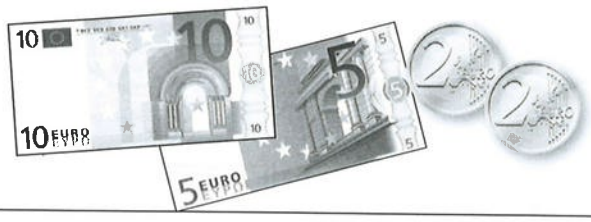	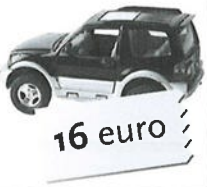 16 euro	_____
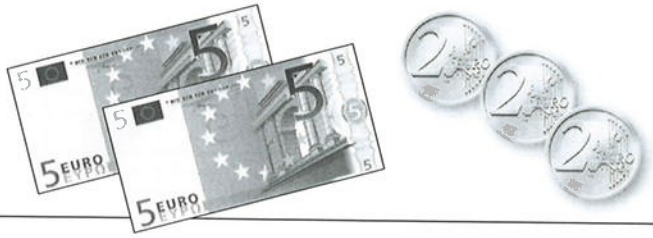	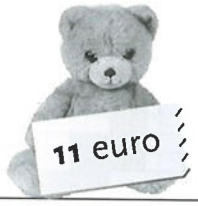 11 euro	_____
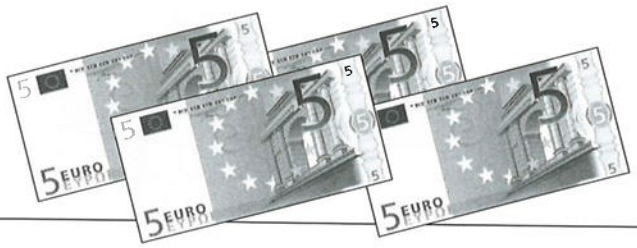	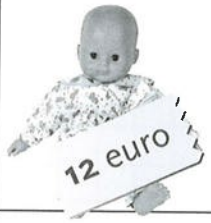 12 euro	_____
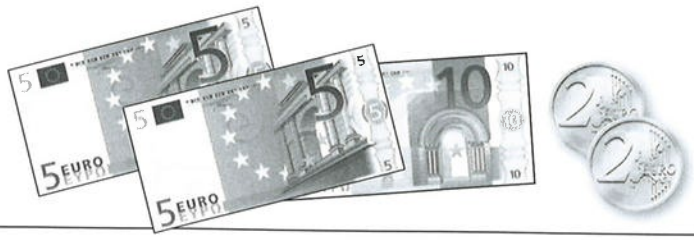	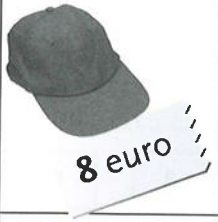 8 euro	_____
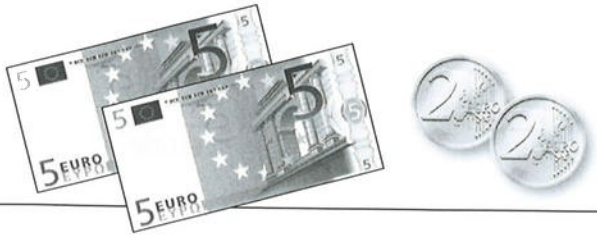	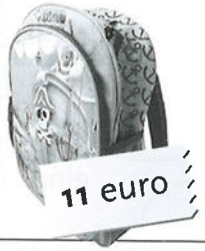 11 euro	_____

16 toverdriehoeken.

vul de getallen 1, 2, 3, 4, 5, 6 in.

tip!

de zijden kun je optellen.

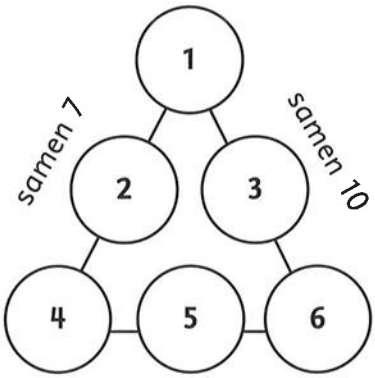

oefenen.

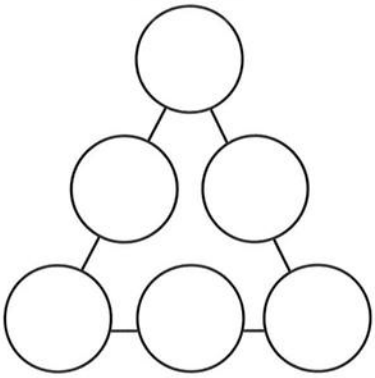

nu elke zijde 9.

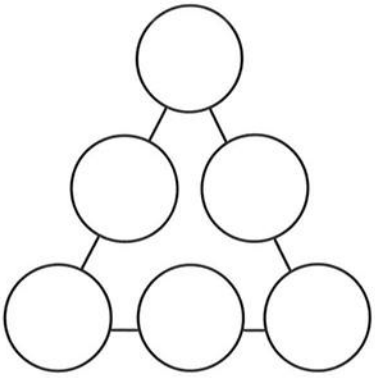

17 hoeveel euro?

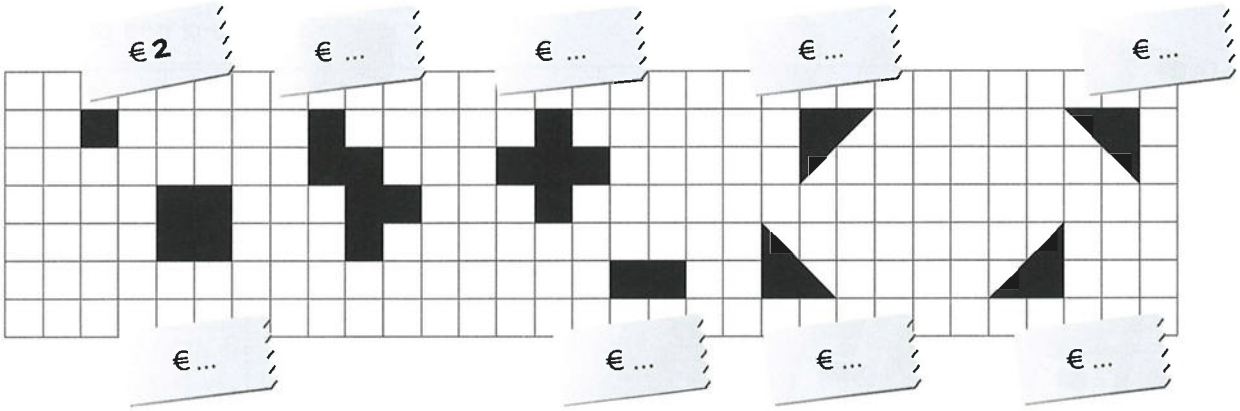

18 teken de pijlen.

tip!

samen de minste punten.

start

3	5	8	9
7	5	3	6
9	6	4	2

einde

samen de meeste punten.

start

3	5	8	9
7	5	3	6
9	6	4	2

einde

19 toverdriehoeken.

vul de getallen 1, 2, 3, 4, 5, 6 in.

oefenen.

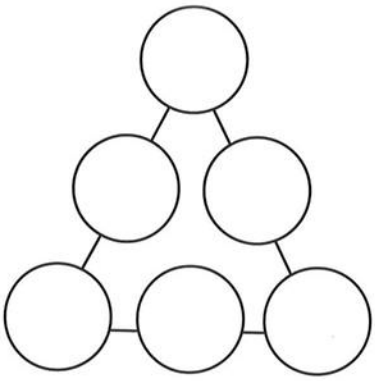

elke zijde 10.

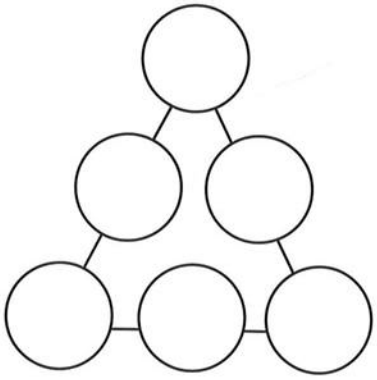

elke zijde 11.

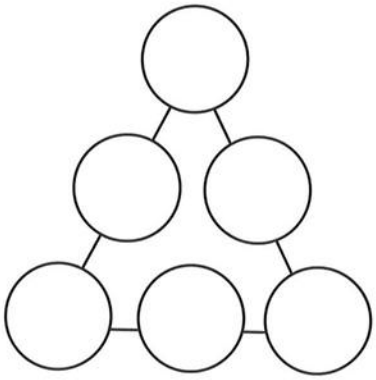

20 teken een weg langs alle huizen.

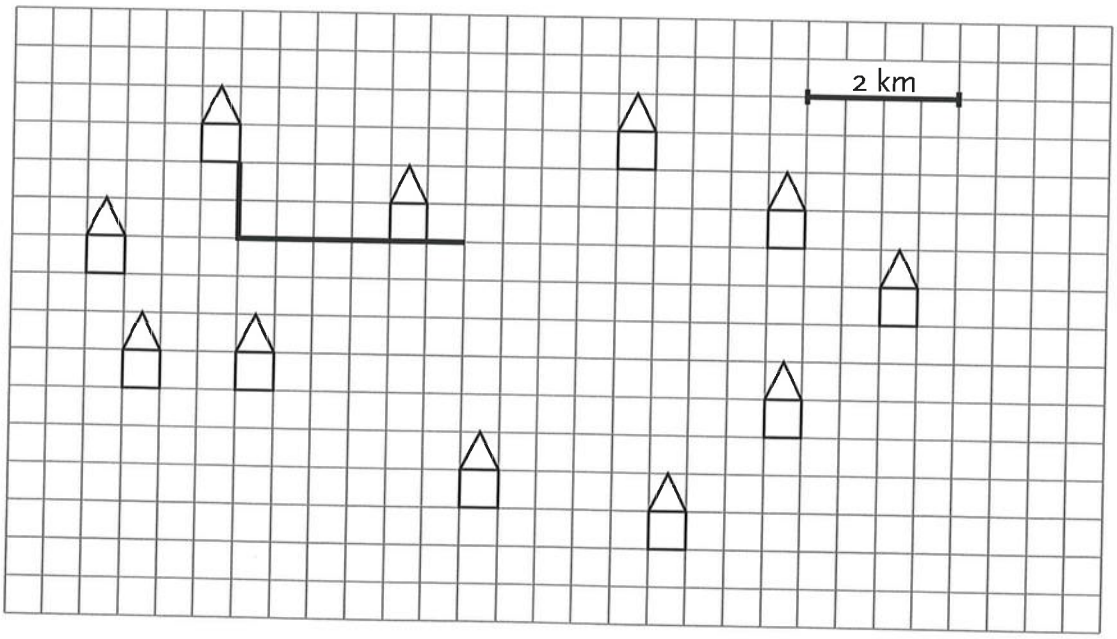

hoe lang is deze weg? _____ km.

21 welke slinger?

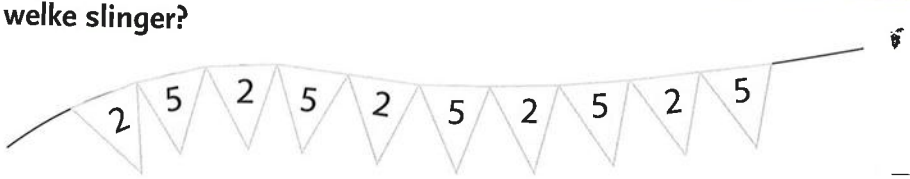

_____ slinger